Какво виждате?

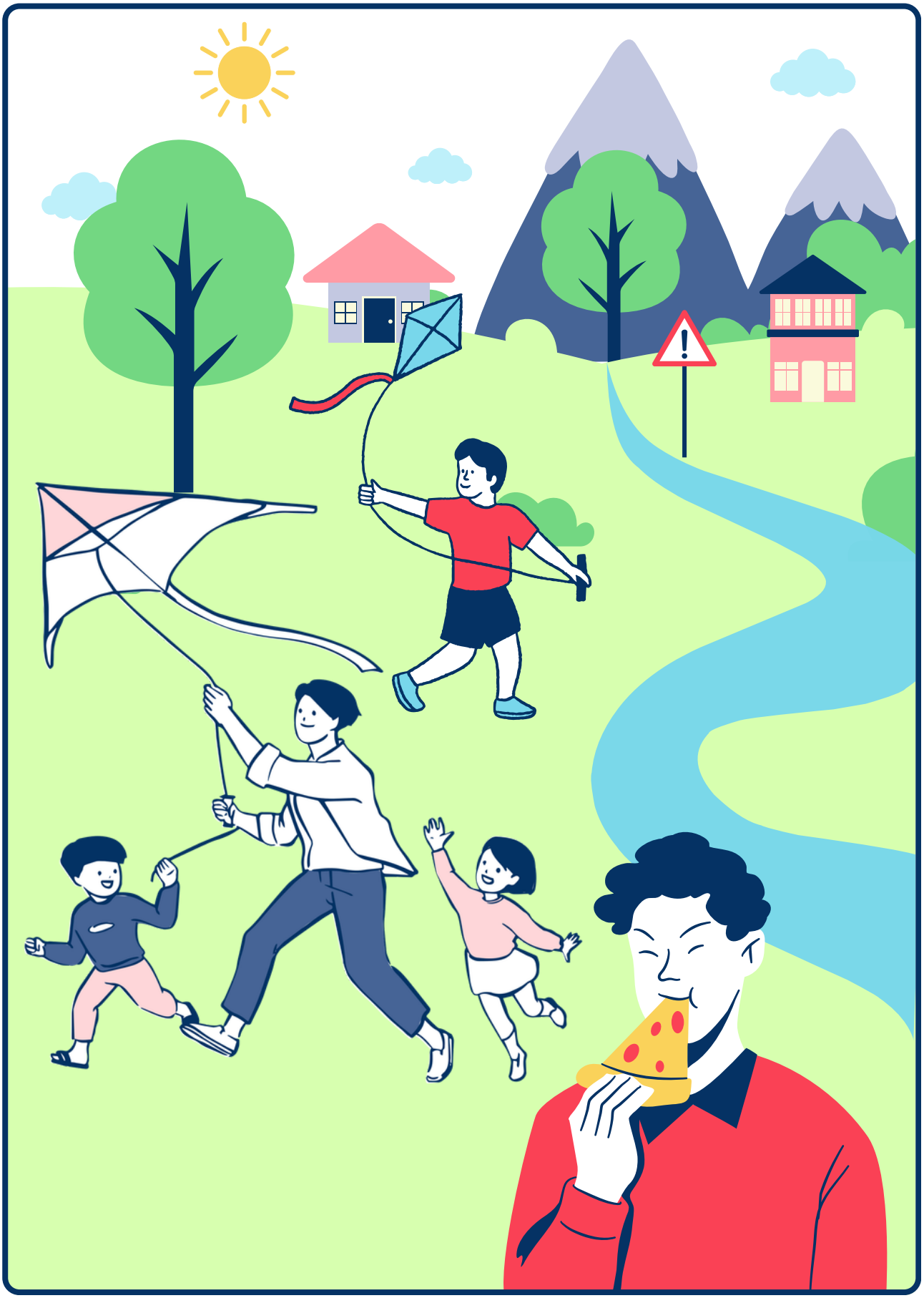

Преброй триъгълниците

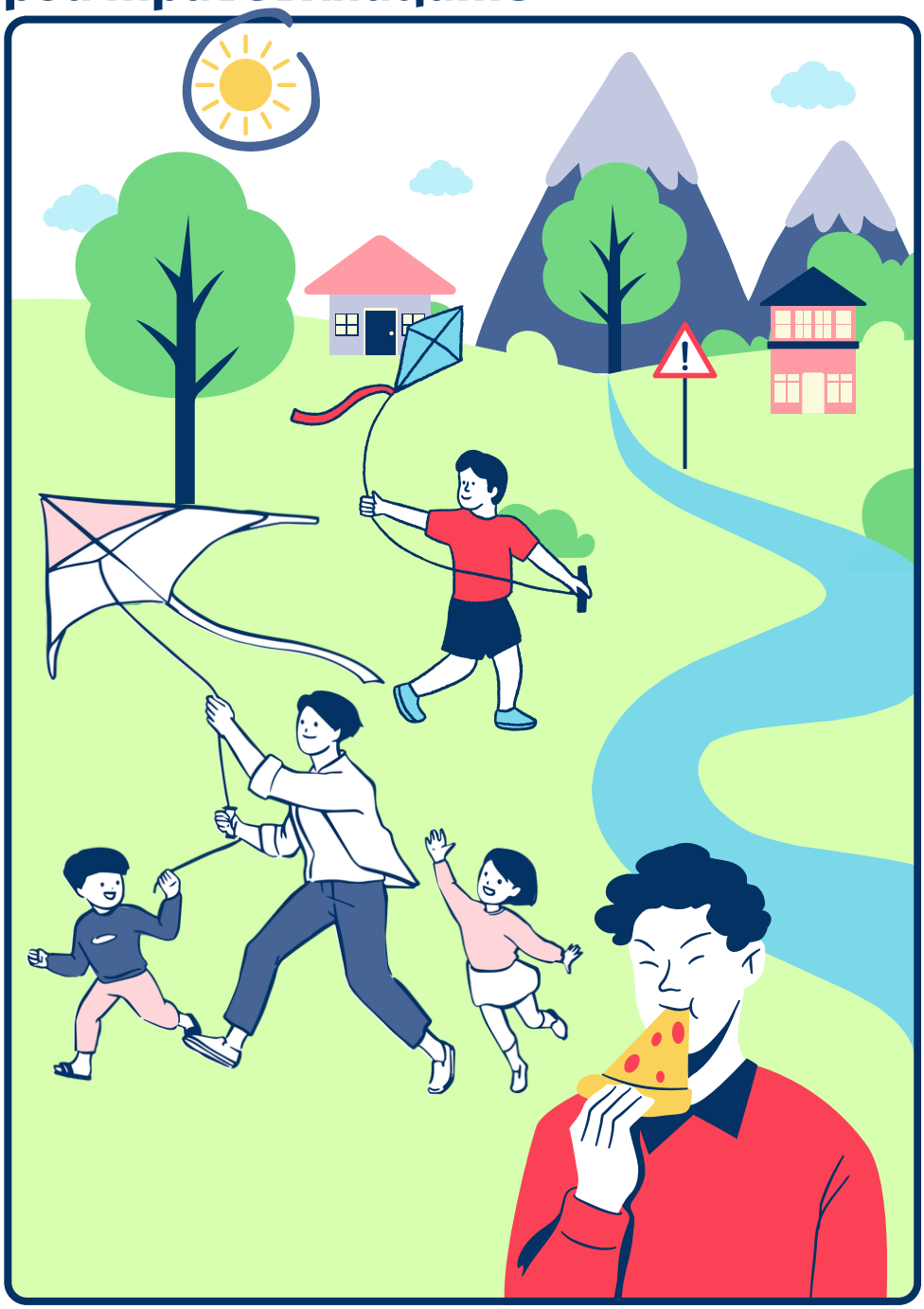

○	△
1	

1 < 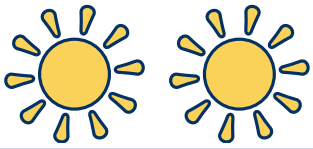

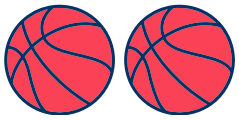 > _____

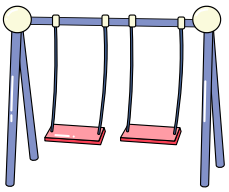 = _____

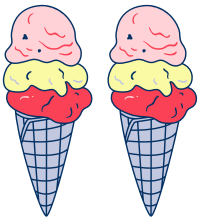 < _____

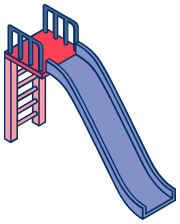 < _____

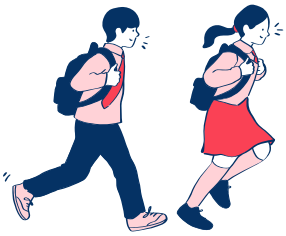 = _____

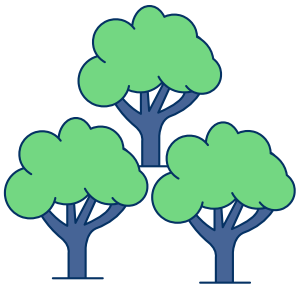 > _____

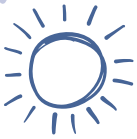

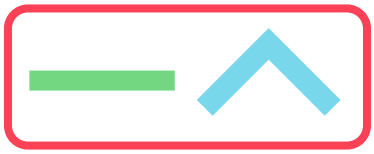

Нарисувайте броя на предметите, които сте попълнили.

1

2

3

4

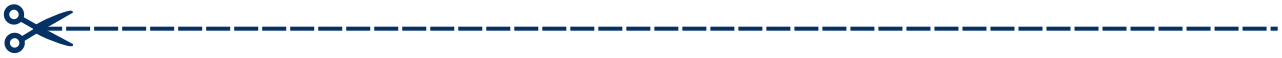

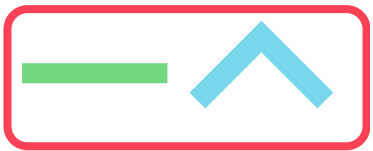

1

2

3

4

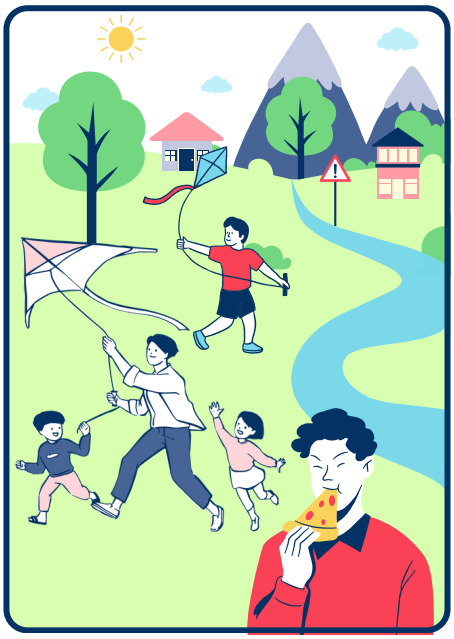

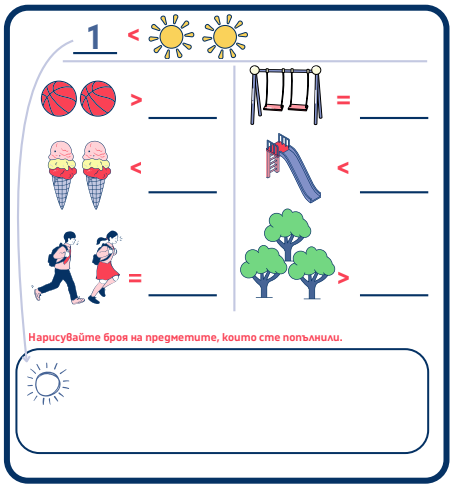
1 <
>
=
<
<
=
>

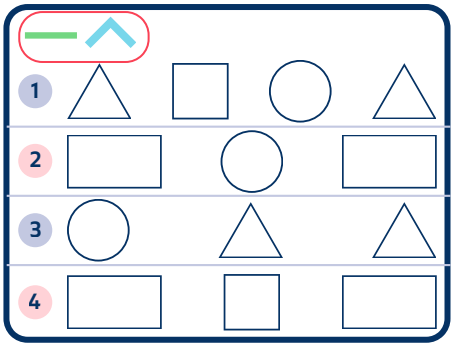

Нарисувайте броя на предметите, които сте попълнили.

1
2
3
4

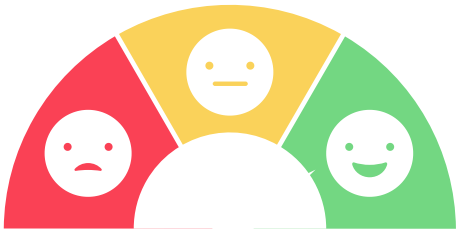

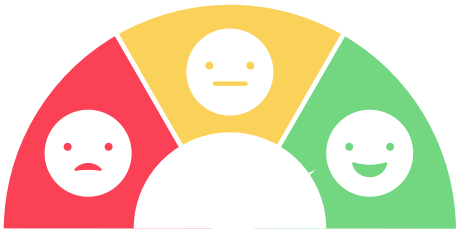

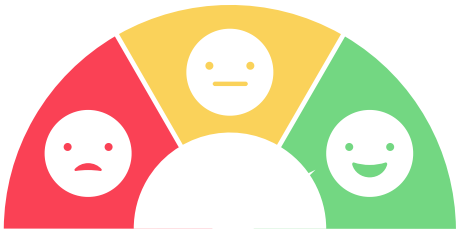