Събираме в реални ситуации

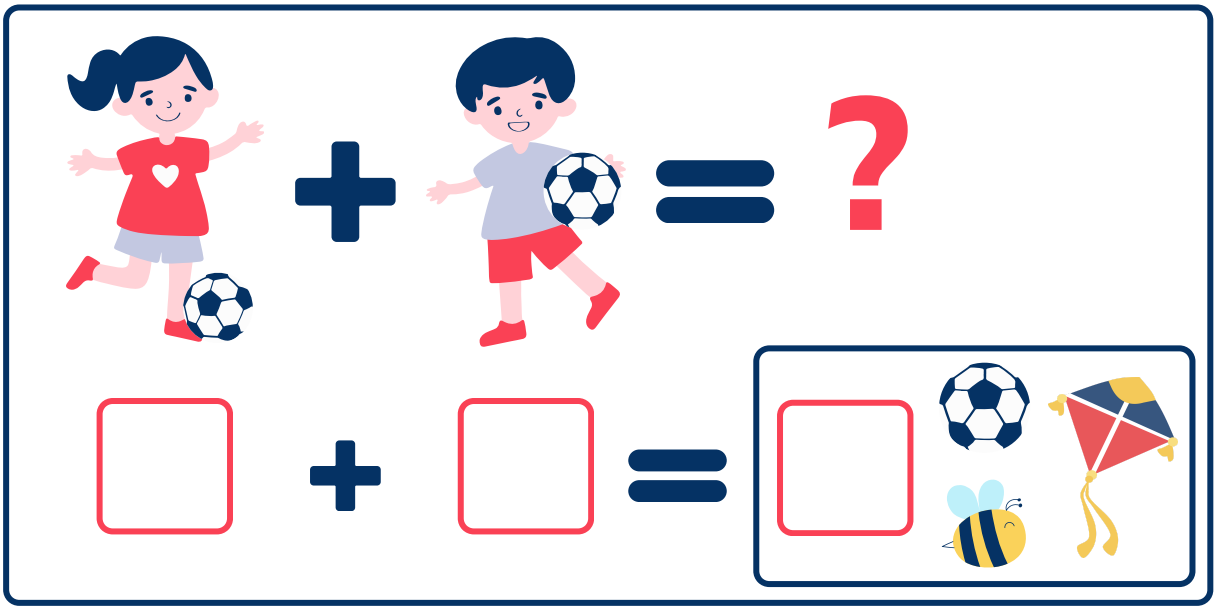

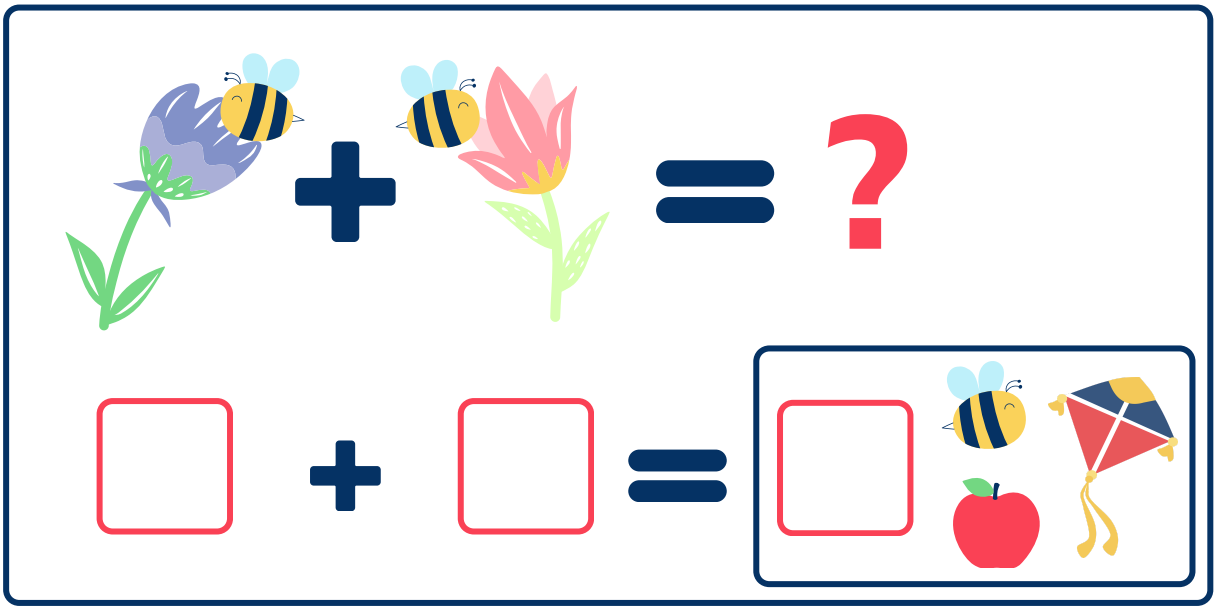

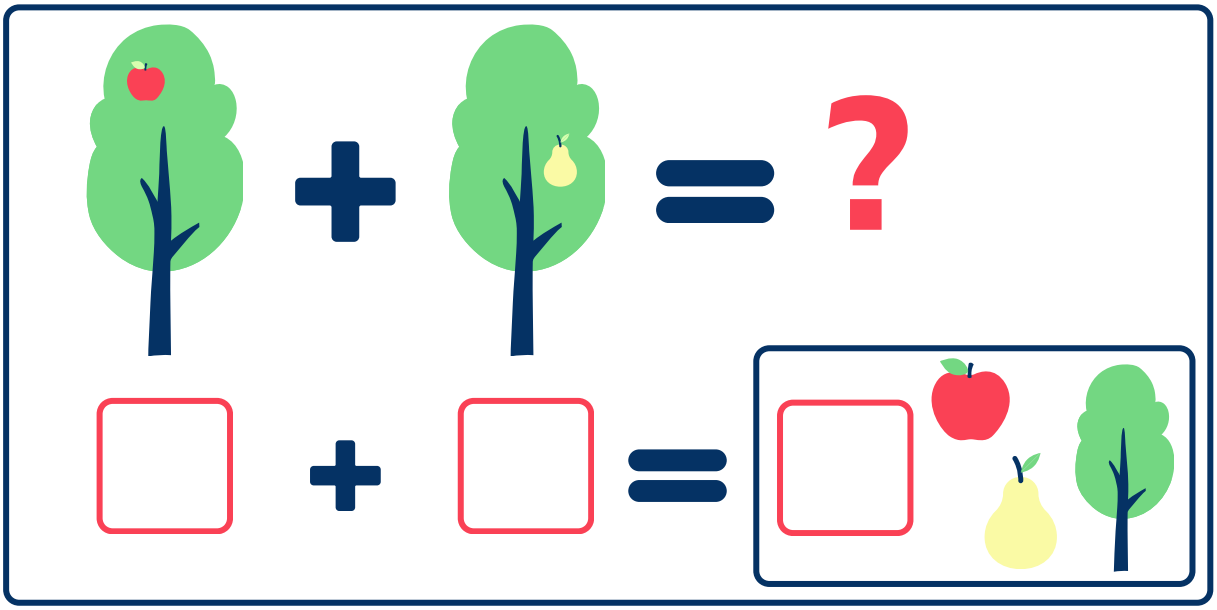

Събираме в реални ситуации

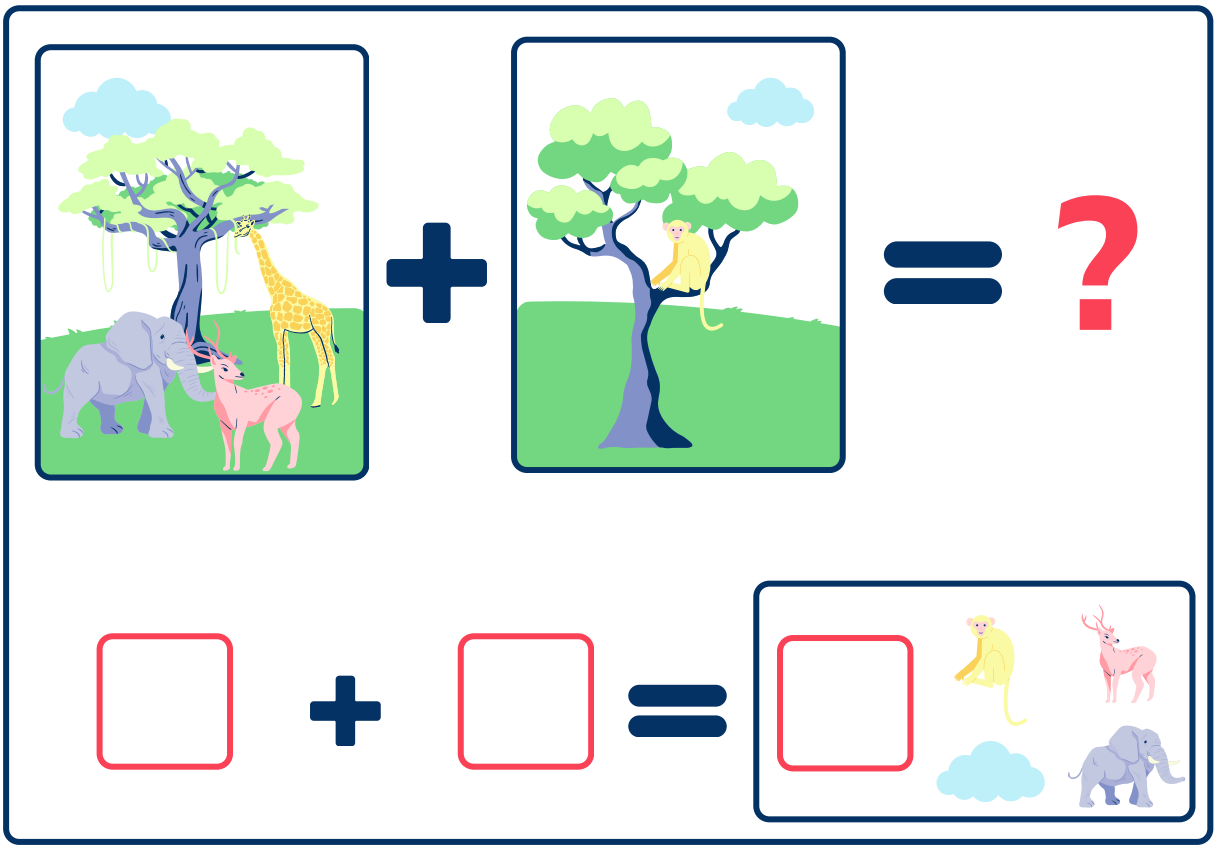

Бонус задача

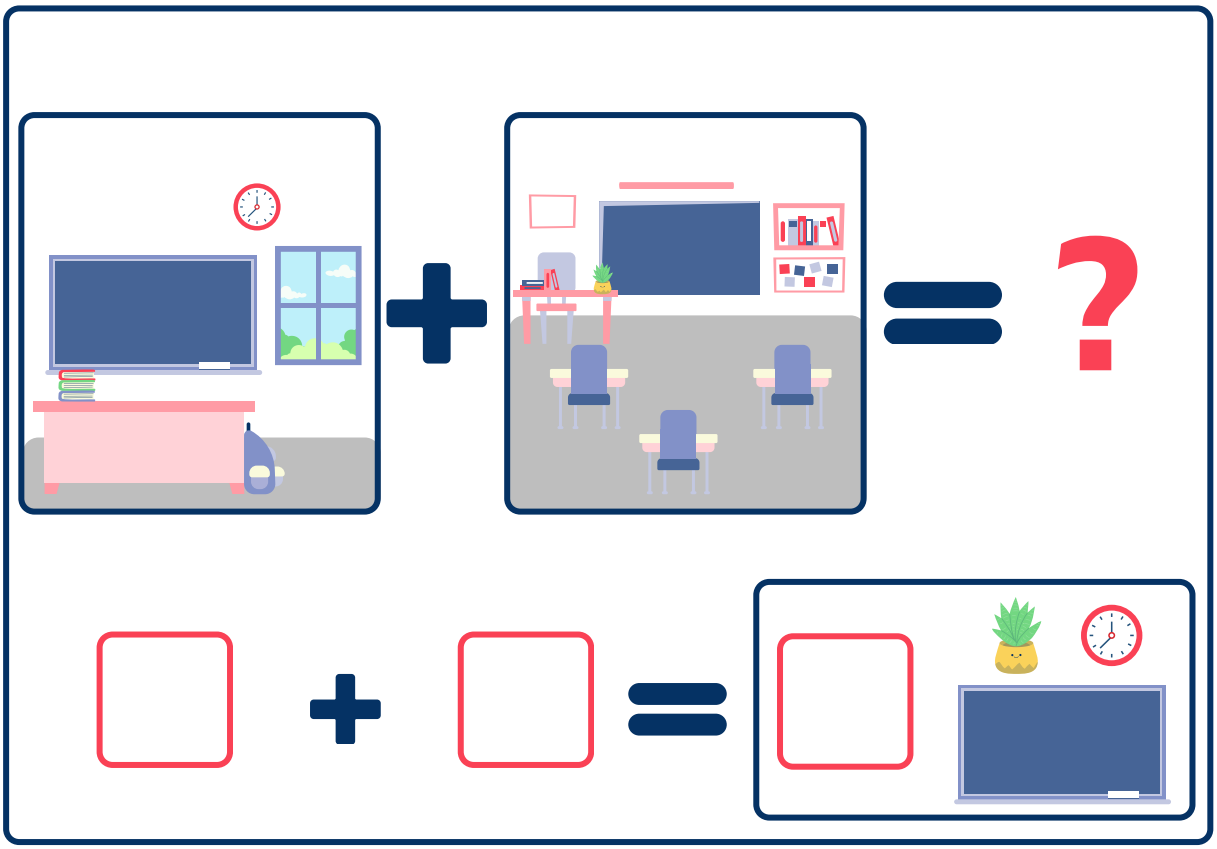

Отговори

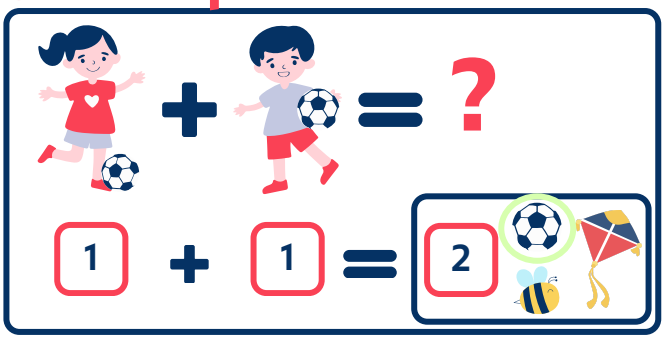

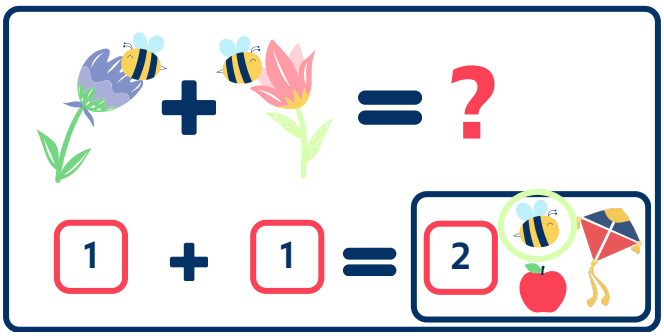

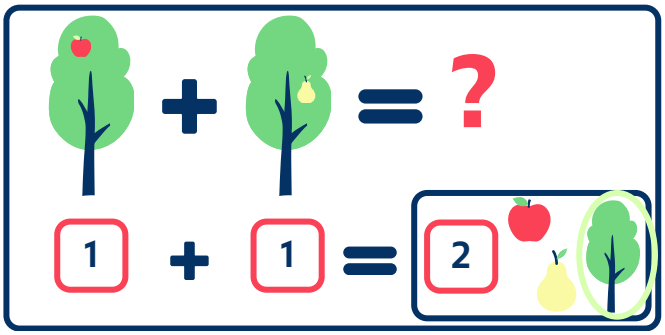

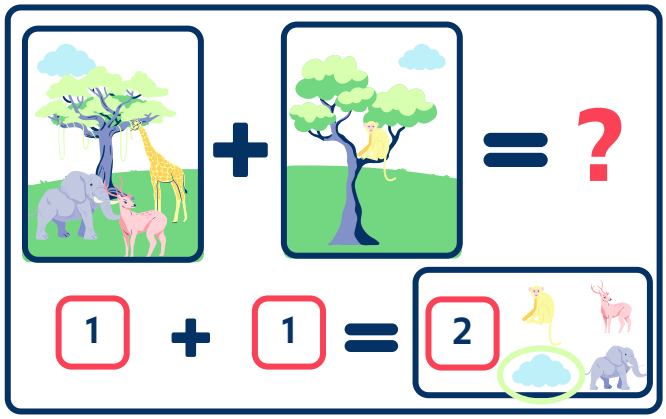

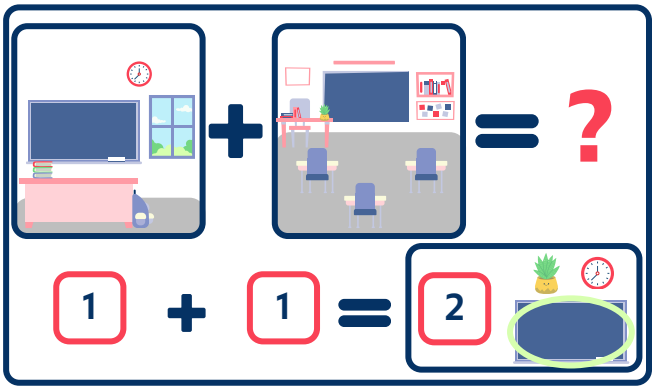

Нарисувай и събери

Попълнете правилно изразите, така че да са верни.

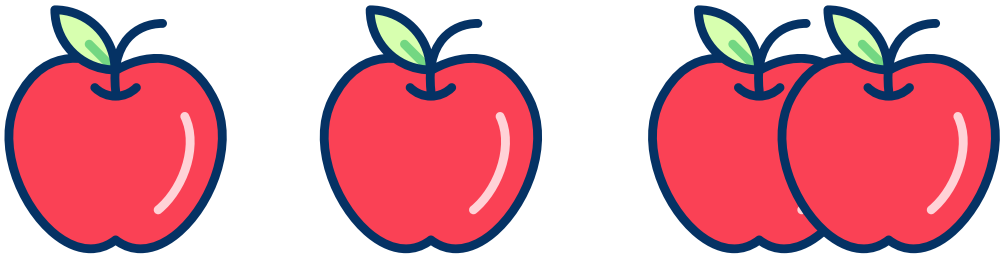

1 + 1 = ☐

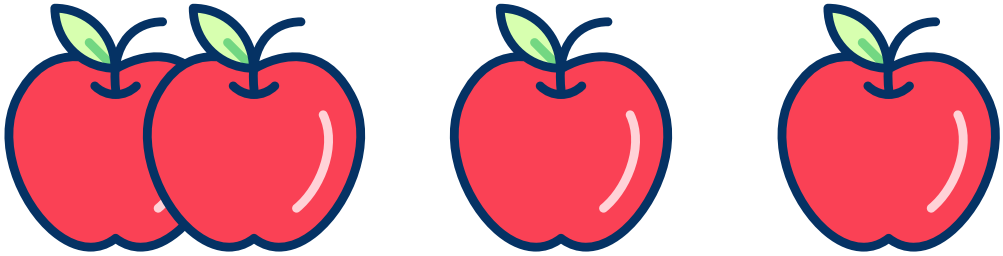

2 = ☐ + ☐

☐ ☐ ☐

1 + 1 = 2

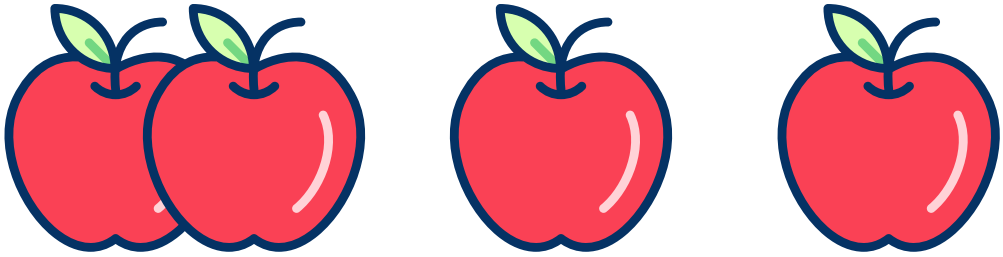

☐ = ☐ + ☐

□ □ □

1 + 1 = 2

□ □ □

2 = □ + □

□ □ 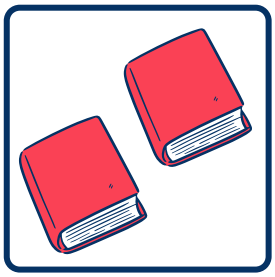

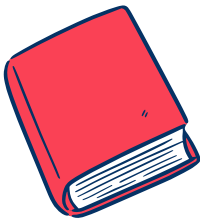

□ + 1 = □

1 + ☐ = 2

☐ = ☐ + ☐

☐ + 1 = ☐